Name Date

ADDITION SENTENCES TO 10 SHEET 2

Draw lines to match the addition picture to the sum and answer.

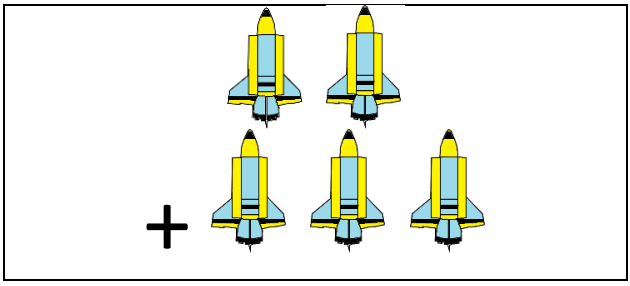

2 + 3

=5

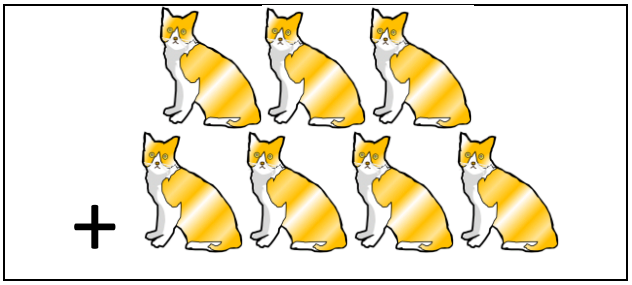

4 + 4

=8

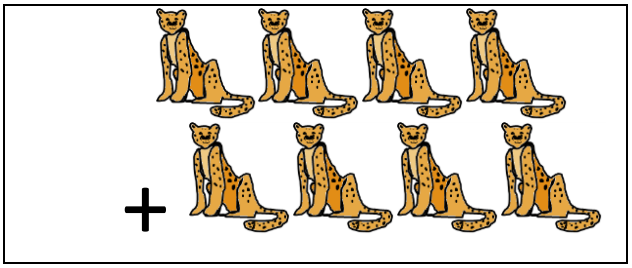

3 + 4

=7

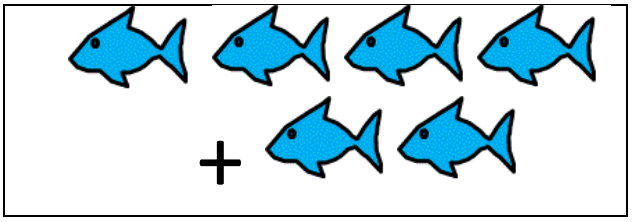

5 + 5

=10

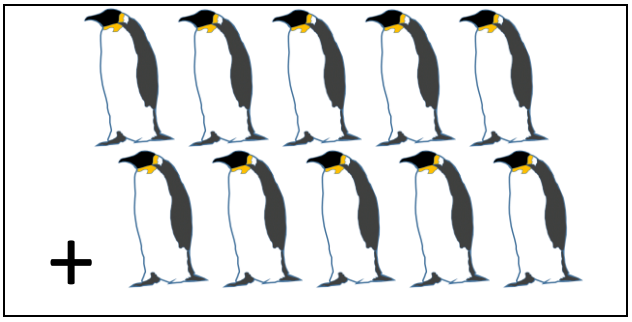

4 + 2

=6

Free Math sheets, Math games and Math help
MATH-SALAMANDERS.COM

Name Date

ADDITION SENTENCES TO 10 SHEET 2 ANSWERS

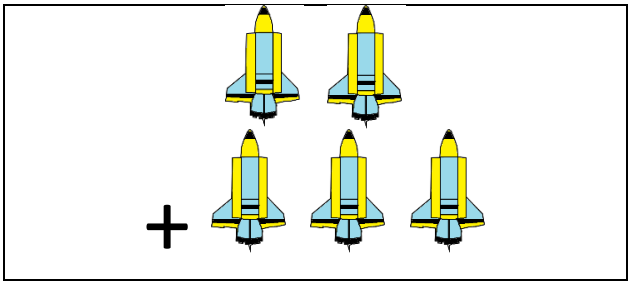

2 + 3 =5

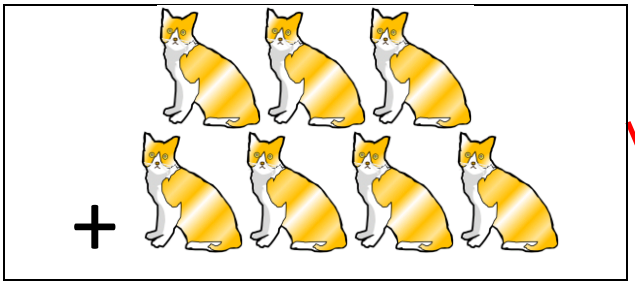

4 + 4 =8

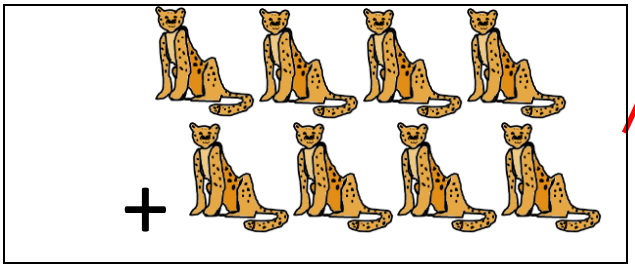

3 + 4 =7

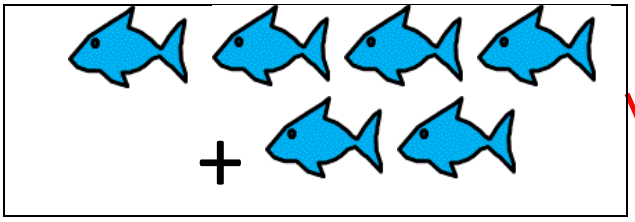

5 + 5 =10

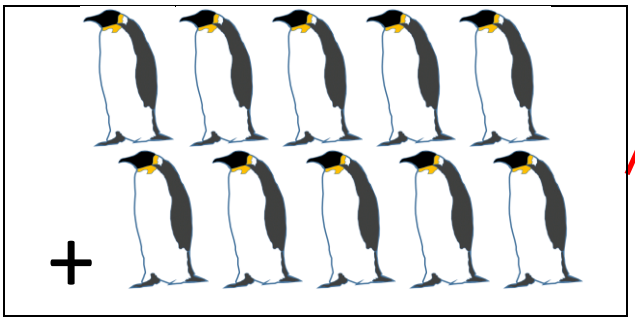

4 + 2 =6

Free Math sheets, Math games and Math help
MATH-SALAMANDERS.COM