Name Date

ADDITION SENTENCES TO 10 SHEET 3

Draw lines to match the addition picture to the sum and answer.

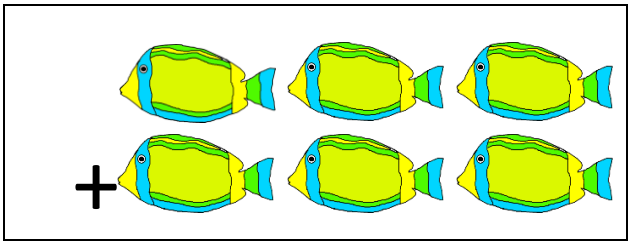

3 + 3

=6

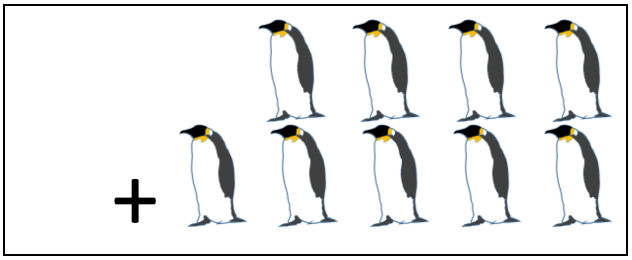

5 + 2

=7

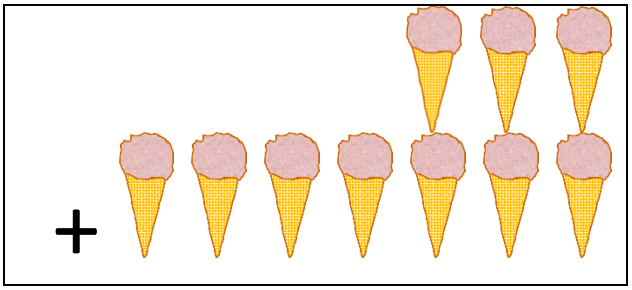

4 + 5

=8

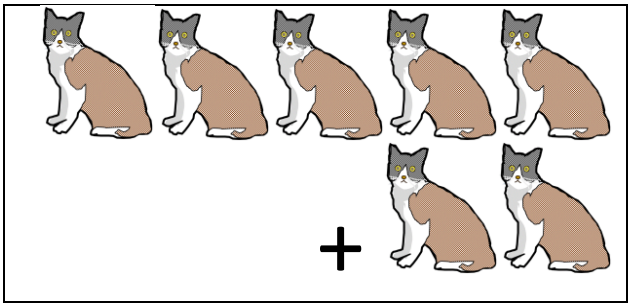

3 + 7

=9

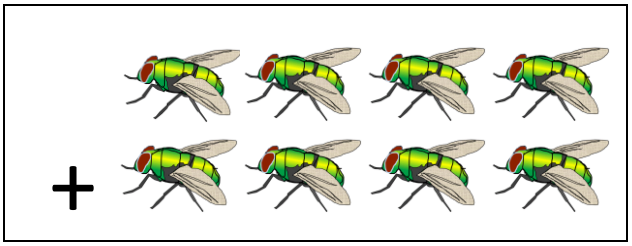

4 + 4

=10

Name Date

ADDITION SENTENCES TO 10 SHEET 3 ANSWERS

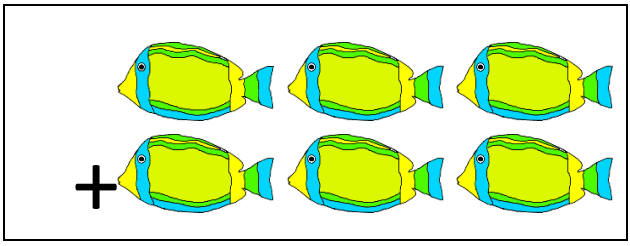

3 + 3 =6

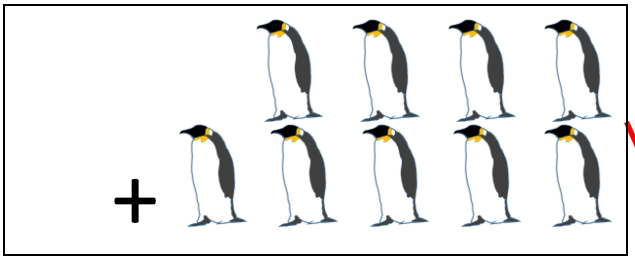

5 + 2 =7

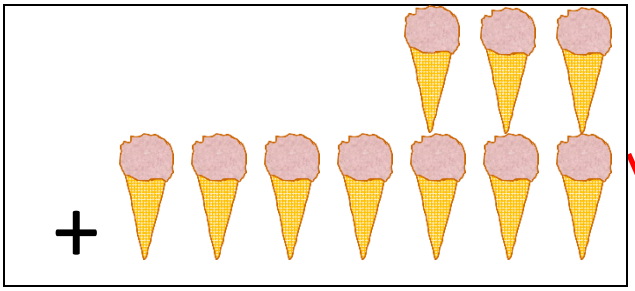

4 + 5 =8

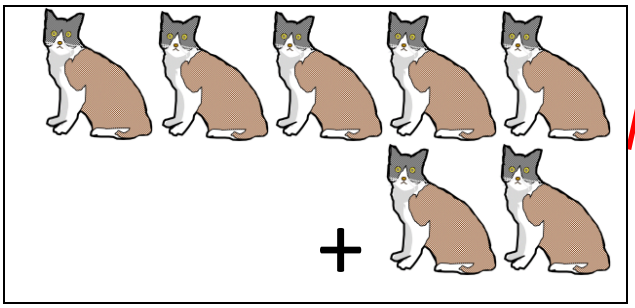

3 + 7 =9

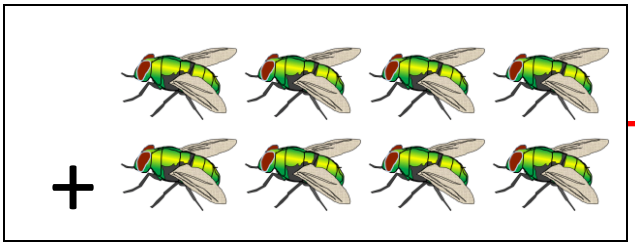

4 + 4 =10

Free Math sheets, Math games and Math help
MATH-SALAMANDERS.COM