Name Date

CORRECT THE TIME TO 5 MINUTES SHEET 1

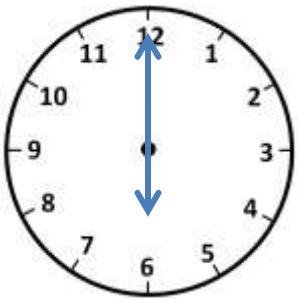

Each of the clocks is 10 minutes slow. Match each clock to the correct digital time.

1:30

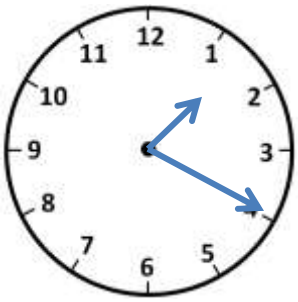

12:05

8:35

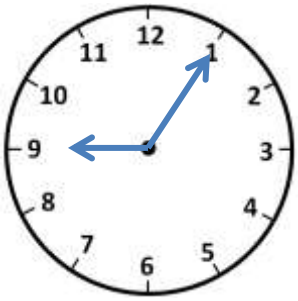

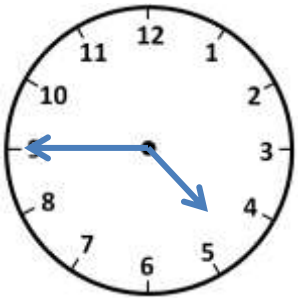

6:10

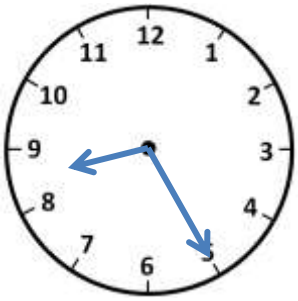

4:55

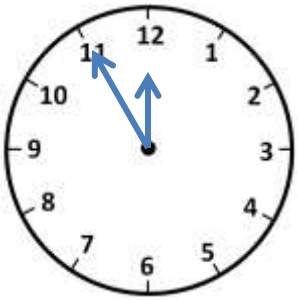

9:15

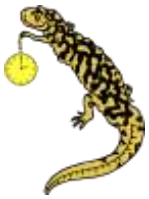

Free Math Sheets, Math Games and Math Help
MATH-SALAMANDERS.COM

Name Date

CORRECT THE TIME TO 5 MINUTES SHEET 1 ANSWERS

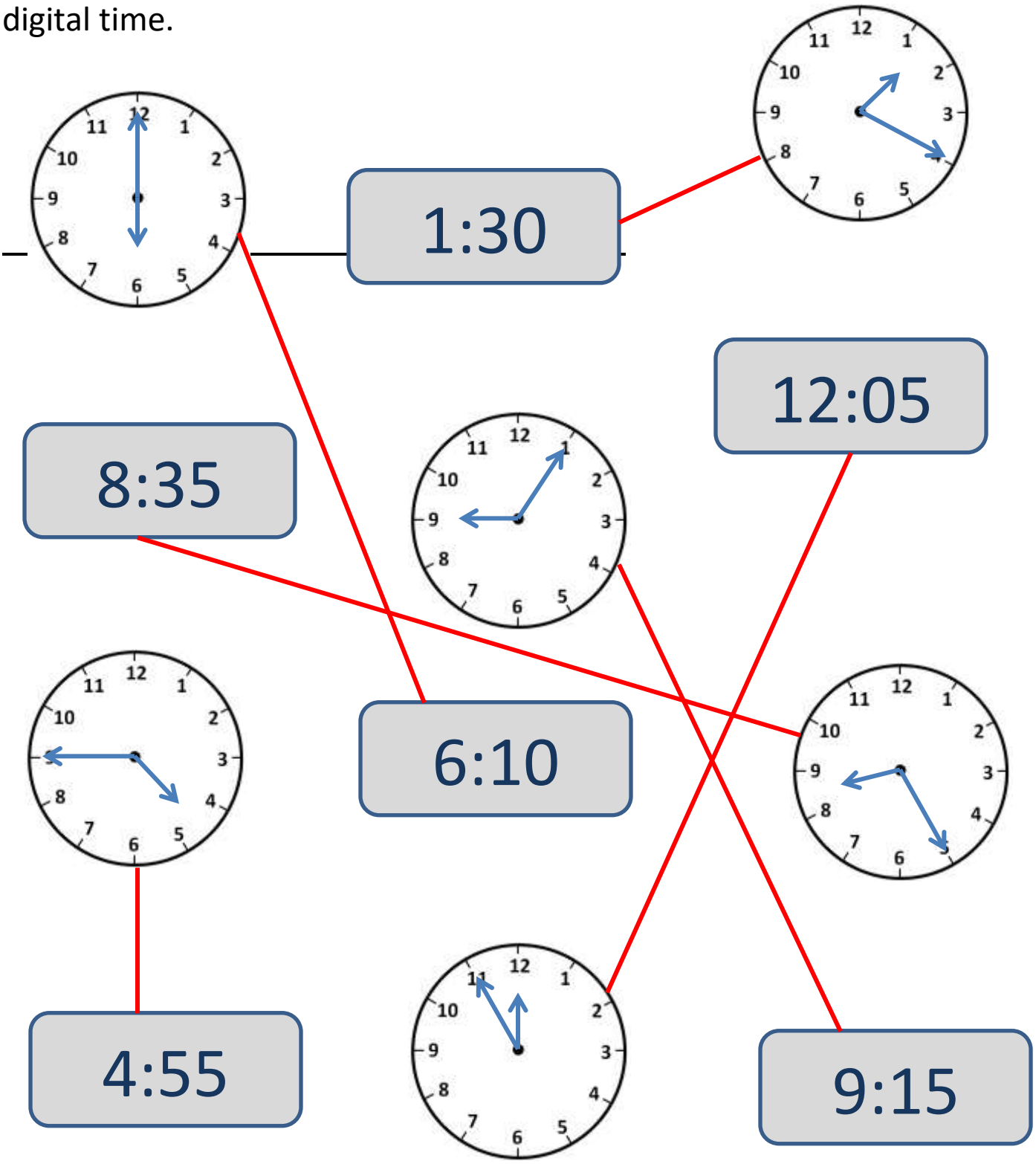

Each of the clocks is 10 minutes slow. Match each clock to the correct digital time.

Free Math Sheets, Math Games and Math Help
MATH-SALAMANDERS.COM