Telling time - quarter hours

Grade 1 Time Worksheet

Write the time below each clock.

1.

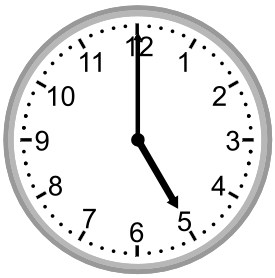

2.

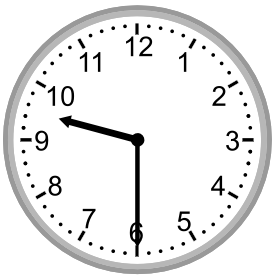

3.

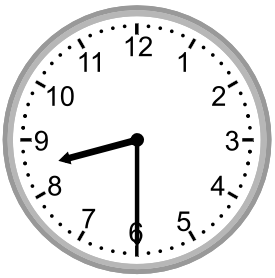

4.

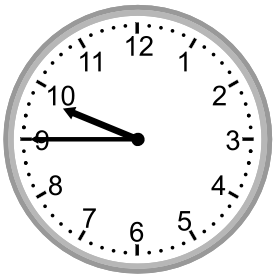

5.

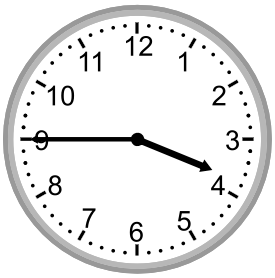

6.

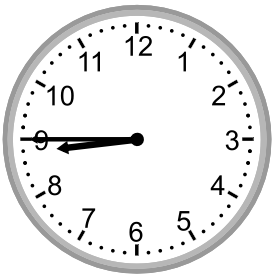

7.

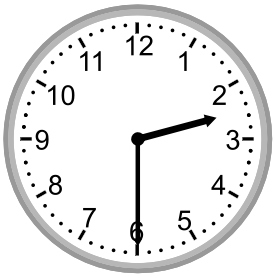

8.

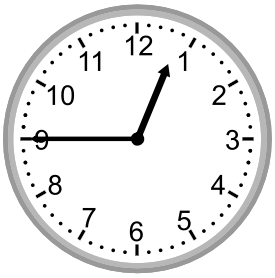

9.

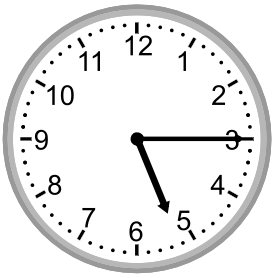

Telling time - quarter hours

Grade 1 Time Worksheet

Write the time below each clock.

1.

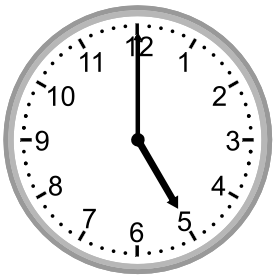

5:00

2.

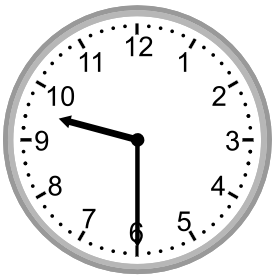

9:30

3.

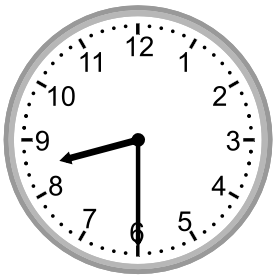

8:30

4.

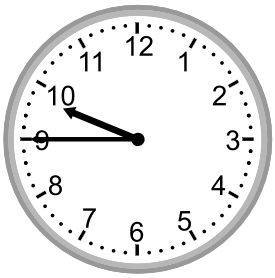

9:45

5.

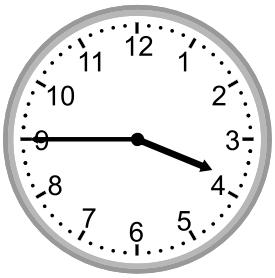

3:45

6.

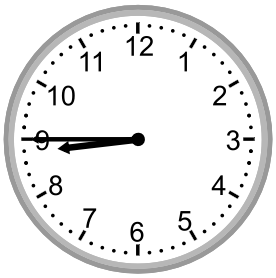

8:45

7.

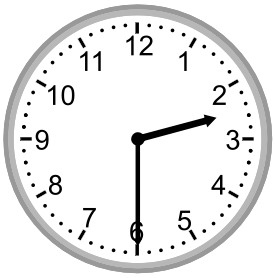

2:30

8.

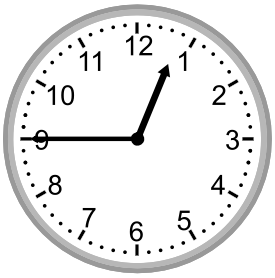

12:45

9.

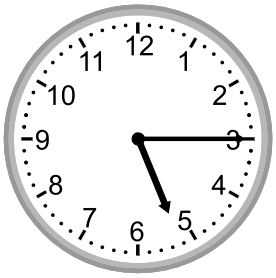

5:15