Telling time - quarter hours

Grade 1 Time Worksheet

Write the time below each clock.

1.

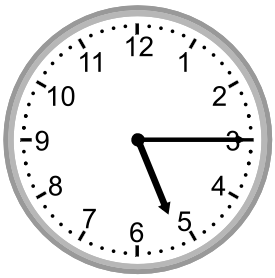

2.

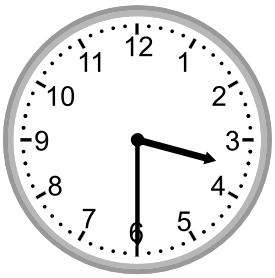

3.

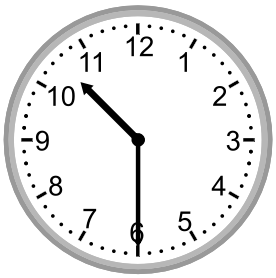

4.

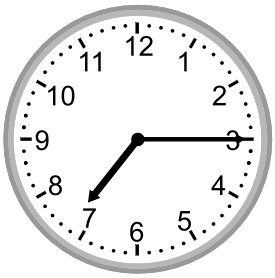

5.

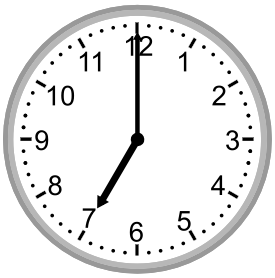

6.

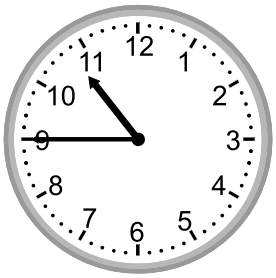

7.

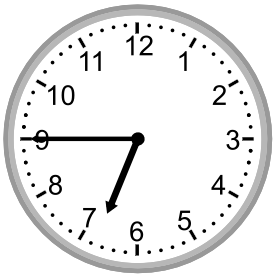

8.

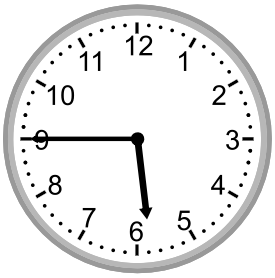

9.

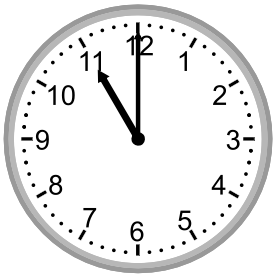

Telling time - quarter hours

Grade 1 Time Worksheet

Write the time below each clock.

1.

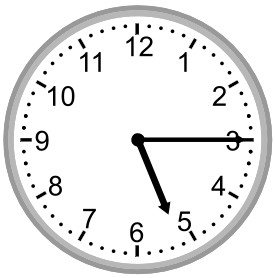

5:15

2.

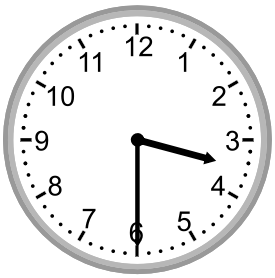

3:30

3.

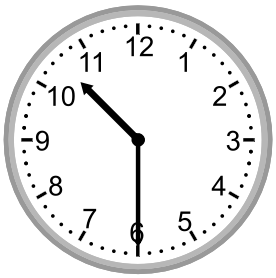

10:30

4.

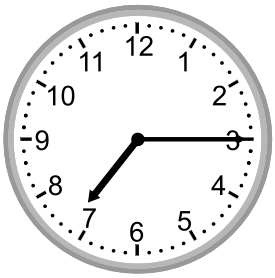

7:15

5.

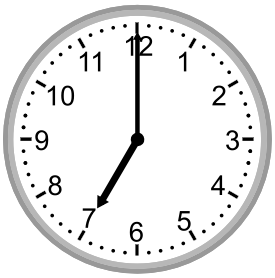

7:00

6.

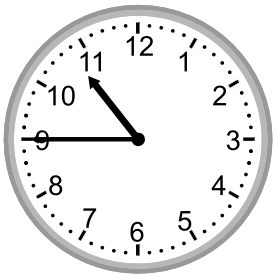

10:45

7.

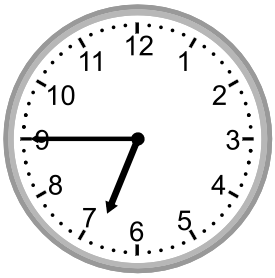

6:45

8.

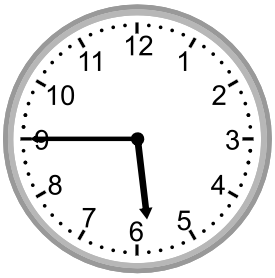

5:45

9.

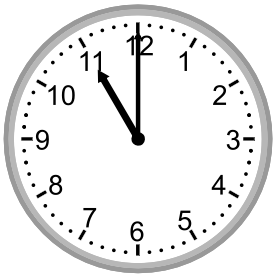

11:00