Telling time - quarter hours

Grade 1 Time Worksheet

Write the time below each clock.

1. 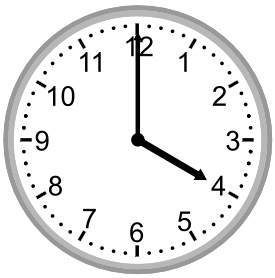

2. 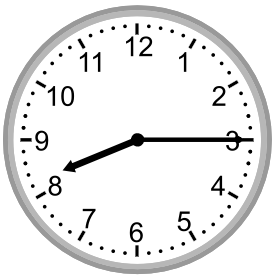

3. 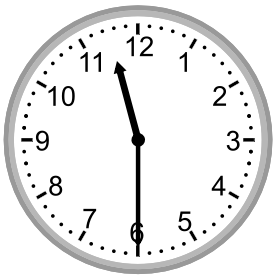

4. 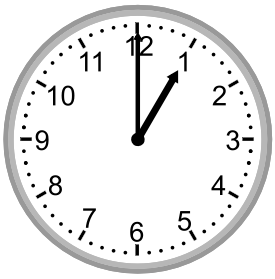

5. 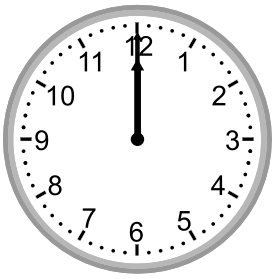

6. 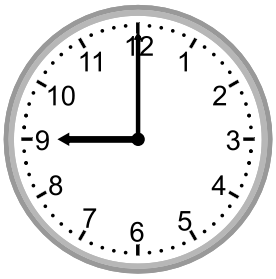

7. 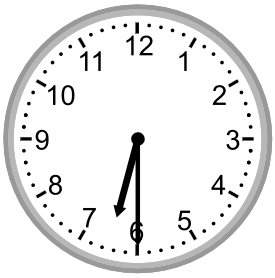

8. 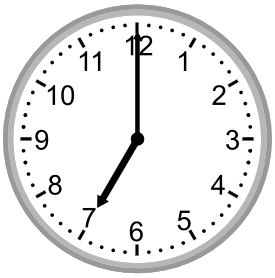

9. 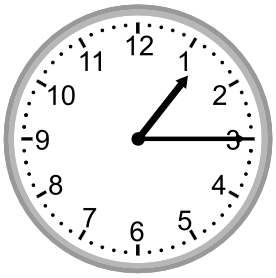

Telling time - quarter hours

Grade 1 Time Worksheet

Write the time below each clock.

1.

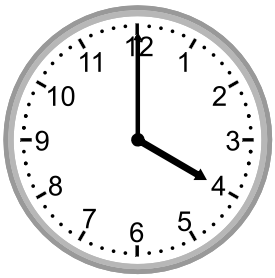

4:00

2.

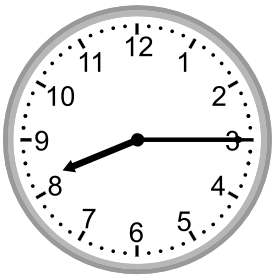

8:15

3.

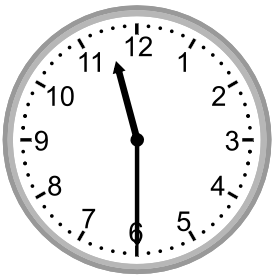

11:30

4.

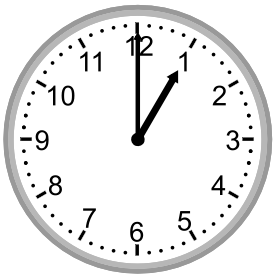

1:00

5.

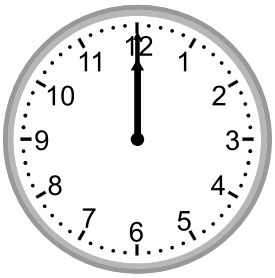

12:00

6.

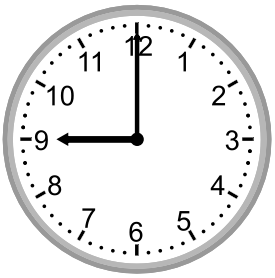

9:00

7.

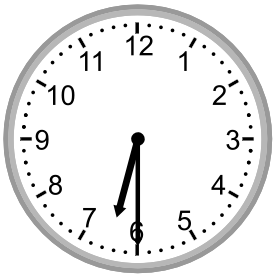

6:30

8.

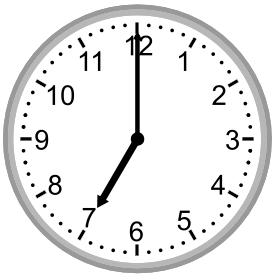

7:00

9.

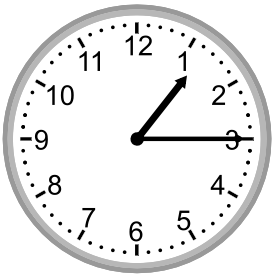

1:15