Telling time - 5 minute intervals (draw the clock)

Grade 2 Time Worksheet

Draw the time shown on each clock.

1.

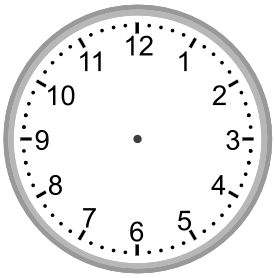

4:40

2.

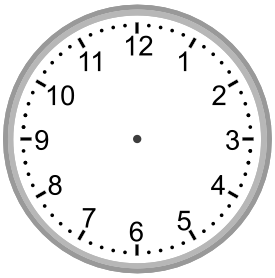

8:50

3.

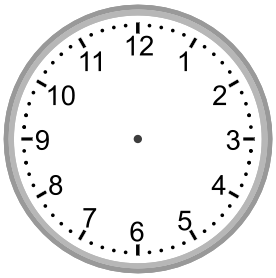

6:45

4.

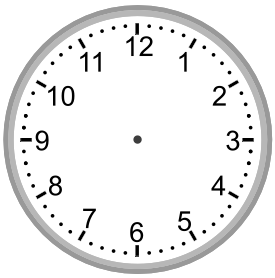

2:40

5.

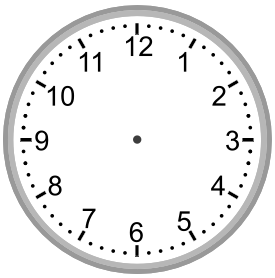

3:25

6.

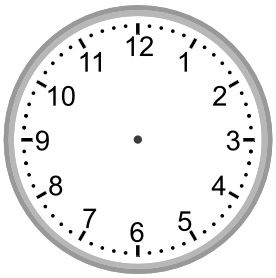

2:25

7.

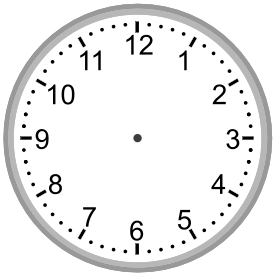

12:55

8.

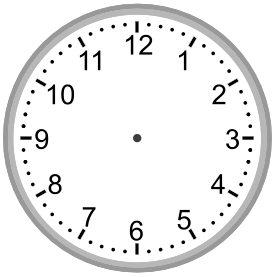

12:20

9.

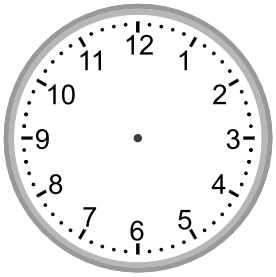

7:30

© www.k5learning.com

Telling time - 5 minute intervals (draw the clock)

Grade 2 Time Worksheet

Draw the time shown on each clock.

1.

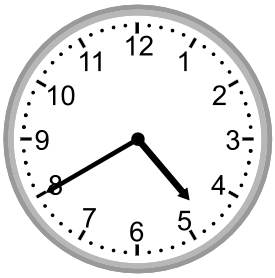

4:40

2.

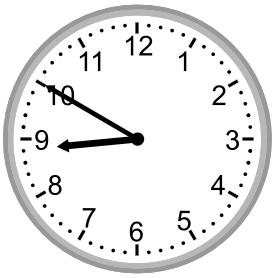

8:50

3.

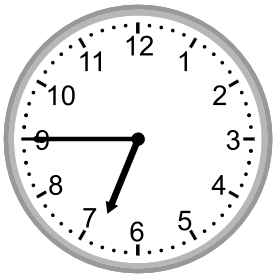

6:45

4.

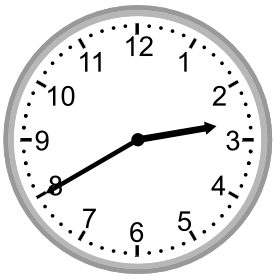

2:40

5.

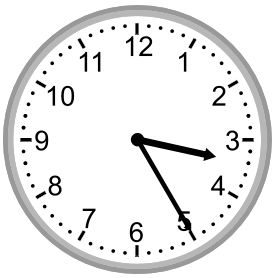

3:25

6.

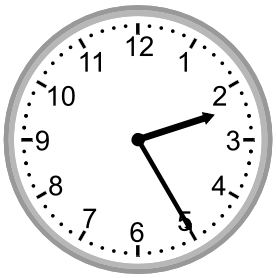

2:25

7.

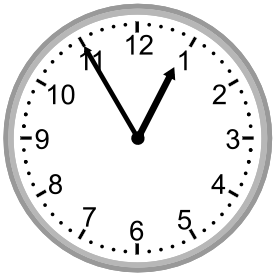

12:55

8.

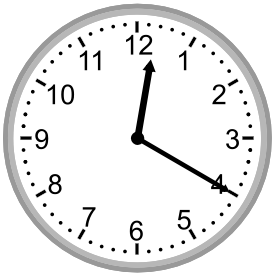

12:20

9.

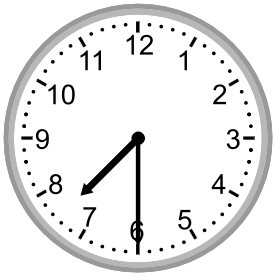

7:30

© www.k5learning.com