Name Date

IDENTIFY 3D SHAPES SHEET 4

Write down the name and number of faces for each 3d shape below.

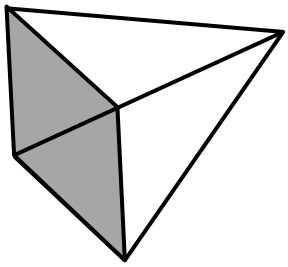	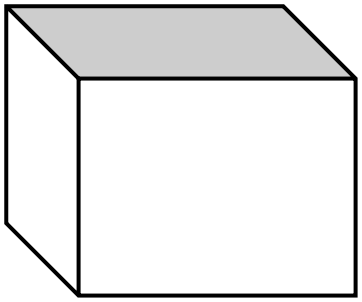	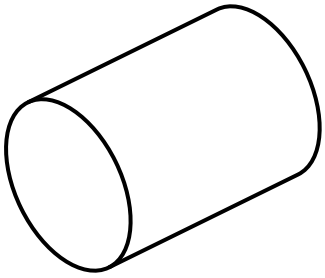
Name of shape Faces:	Name of shape Faces:	Name of shape Faces:
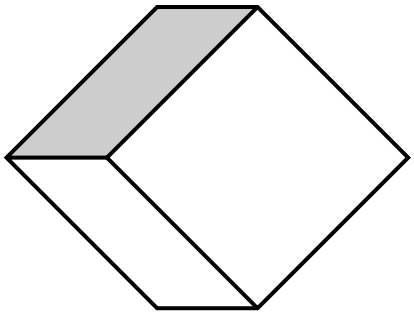	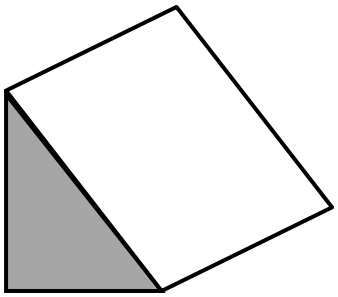	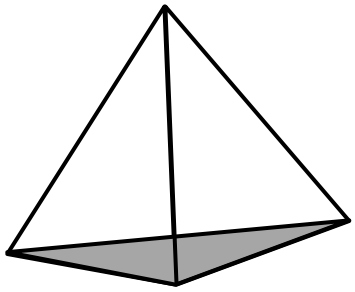
Name of shape Faces:	Name of shape Faces:	Name of shape Faces:

Triangular prism	Cuboid	Cylinder
Square based pyramid	Triangular based pyramid	Cube

Free Math Sheets, Math Games and Math Help
MATH-SALAMANDERS.COM

Name Date

IDENTIFY 3D SHAPES SHEET 4 ANSWERS

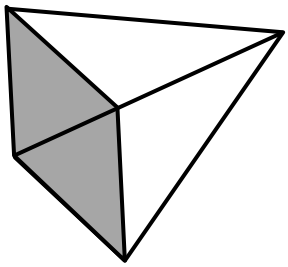	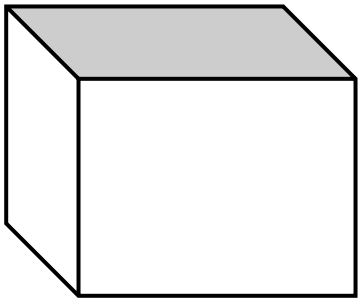	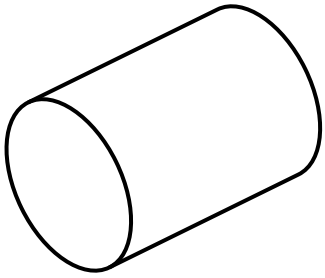
Square based pyramid Faces: 5	Cuboid Faces: 6	Cylinder Faces: 3
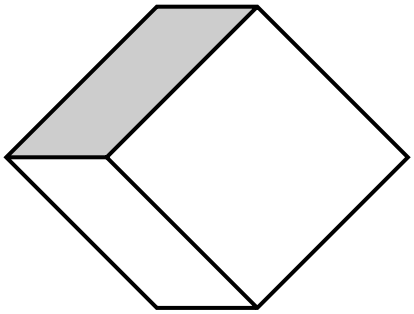	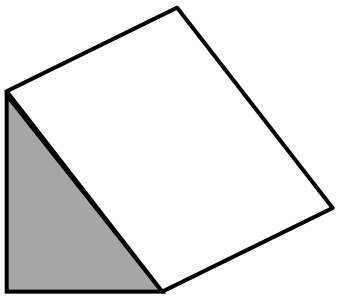	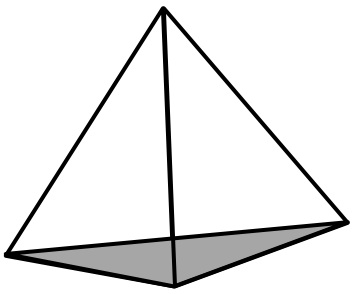
Cube Faces: 6	Triangular prism Faces: 5	Triangular based pyramid Faces: 4

Free Math Sheets, Math Games and Math Help
MATH-SALAMANDERS.COM