Naming Fractions

Name:

Determine which letter best describes the shaded portion.

1)

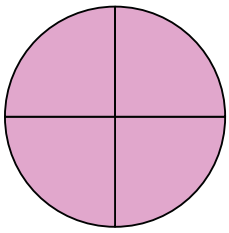

A. Two Quarters
B. Four Quarters
C. One Quarter

2)

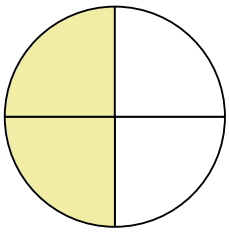

A. Two Quarters
B. One Quarter
C. Three Quarters

3)

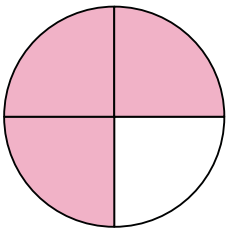

A. Two Quarters
B. One Quarter
C. Three Quarters

4)

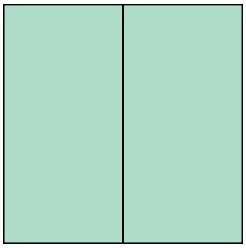

A. Two Halves
B. Two Quarters
C. One Quarter

5)

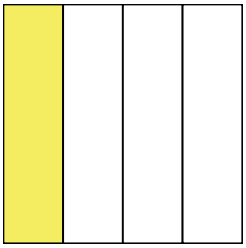

A. Two Quarters
B. One Quarter
C. Three Quarters

6)

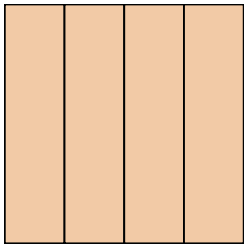

A. Two Quarters
B. Four-Fourths
C. One Quarter

7)

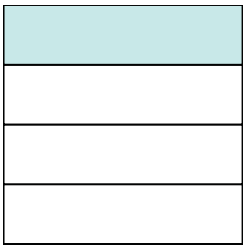

A. Two Quarters
B. One-Fourth
C. Three Quarters

8)

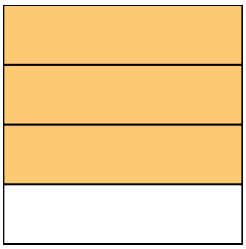

A. Two Quarters
B. Three-Fourths
C. One Quarter

9)

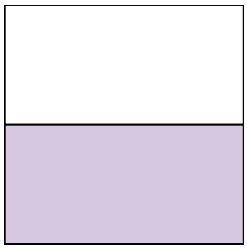

A. One Quarter
B. Three Quarters
C. One Half

10)

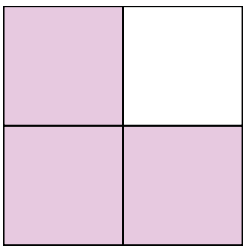

A. One Quarter
B. Three-Fourths
C. Two Quarters

11)

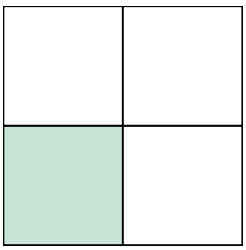

A. Three Quarters
B. Two Quarters
C. One Quarter

12)

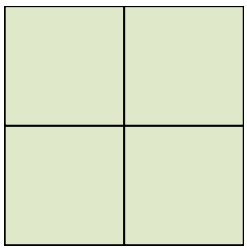

A. Four Quarters
B. One Quarter
C. Two Quarters

Answers

1. _____
2. _____
3. _____
4. _____
5. _____
6. _____
7. _____
8. _____
9. _____
10. _____
11. _____
12. _____

1-10	92	83	75	67	58	50	42	33	25	17
11-12	8	0								

Naming Fractions

Name: **Answer Key**

Determine which letter best describes the shaded portion.

1)

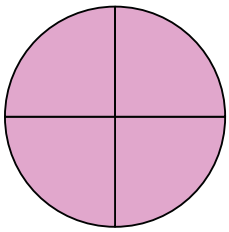

A. Two Quarters
B. Four Quarters
C. One Quarter

2)

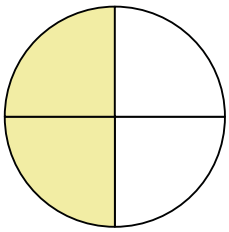

A. Two Quarters
B. One Quarter
C. Three Quarters

3)

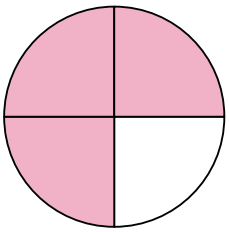

A. Two Quarters
B. One Quarter
C. Three Quarters

4)

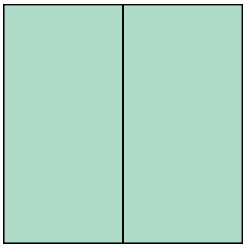

A. Two Halves
B. Two Quarters
C. One Quarter

5)

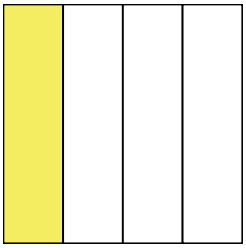

A. Two Quarters
B. One Quarter
C. Three Quarters

6)

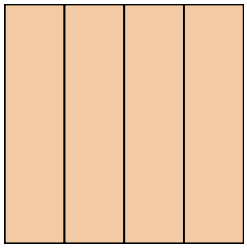

A. Two Quarters
B. Four-Fourths
C. One Quarter

7)

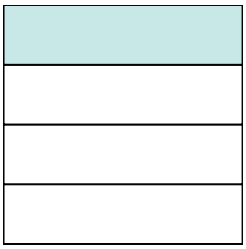

A. Two Quarters
B. One-Fourth
C. Three Quarters

8)

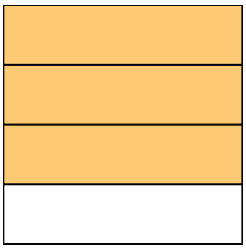

A. Two Quarters
B. Three-Fourths
C. One Quarter

9)

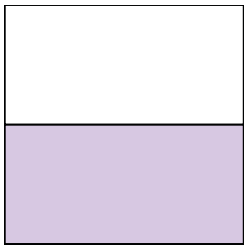

A. One Quarter
B. Three Quarters
C. One Half

10)

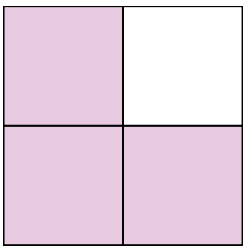

A. One Quarter
B. Three-Fourths
C. Two Quarters

11)

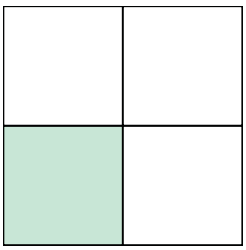

A. Three Quarters
B. Two Quarters
C. One Quarter

12)

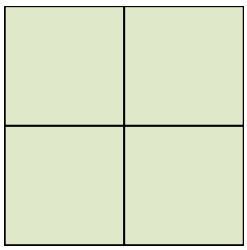

A. Four Quarters
B. One Quarter
C. Two Quarters

Answers

1. B
2. A
3. C
4. A
5. B
6. B
7. B
8. B
9. C
10. B
11. C
12. A

1-10	92	83	75	67	58	50	42	33	25	17
11-12	8	0								