Naming Fractions

Name:

Determine which letter best describes the shaded portion.

1)

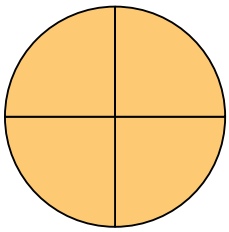

A. One Quarter
B. Four Quarters
C. Two Quarters

2)

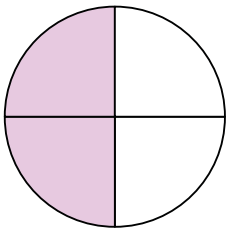

A. Three Quarters
B. One Quarter
C. Two Quarters

3)

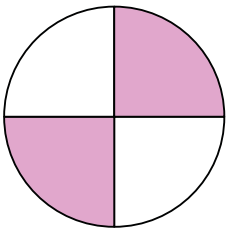

A. One Quarter
B. Two-Fourths
C. Three Quarters

4)

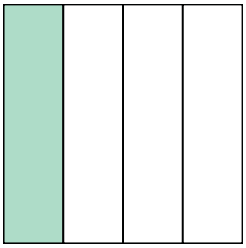

A. Two Quarters
B. Three Quarters
C. One-Fourth

5)

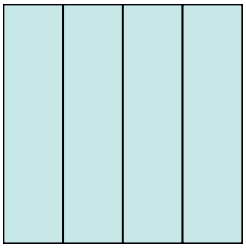

A. Four-Fourths
B. Two Quarters
C. One Quarter

6)

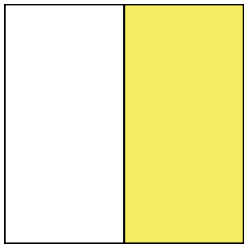

A. Three Quarters
B. One Quarter
C. One Half

7)

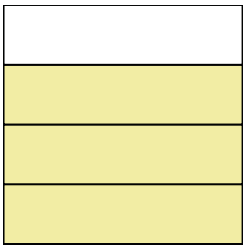

A. Two Quarters
B. One Quarter
C. Three Quarters

8)

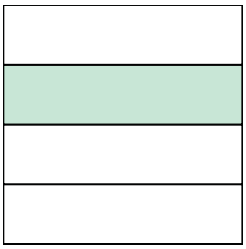

A. Two Quarters
B. One Quarter
C. Three Quarters

9)

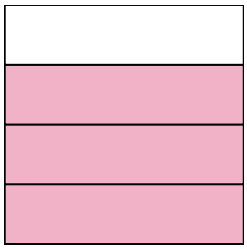

A. Two Quarters
B. Three-Fourths
C. One Quarter

10)

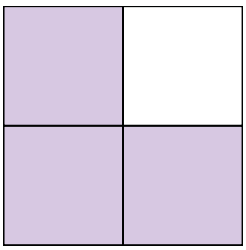

A. One Quarter
B. Three Quarters
C. Two Quarters

11)

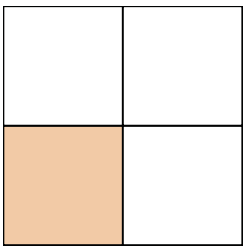

A. One Quarter
B. Two Quarters
C. Three Quarters

12)

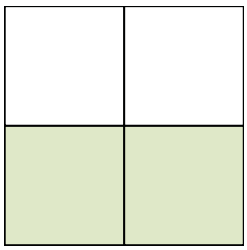

A. Three Quarters
B. Two-Fourths
C. One Quarter

Answers

1. _____
2. _____
3. _____
4. _____
5. _____
6. _____
7. _____
8. _____
9. _____
10. _____
11. _____
12. _____

1-10	92	83	75	67	58	50	42	33	25	17
11-12	8	0								

Naming Fractions

Name: **Answer Key**

Determine which letter best describes the shaded portion.

1)

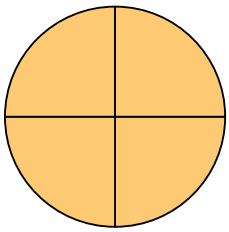

A. One Quarter
B. Four Quarters
C. Two Quarters

2)

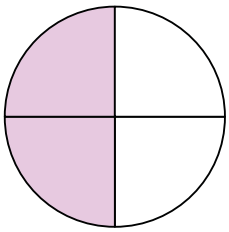

A. Three Quarters
B. One Quarter
C. Two Quarters

3)

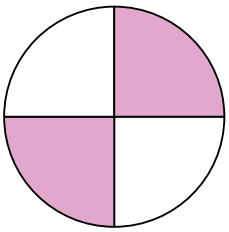

A. One Quarter
B. Two-Fourths
C. Three Quarters

4)

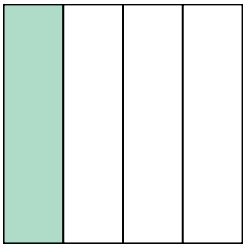

A. Two Quarters
B. Three Quarters
C. One-Fourth

5)

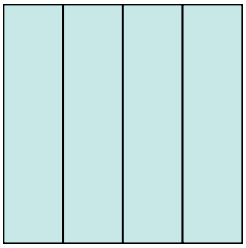

A. Four-Fourths
B. Two Quarters
C. One Quarter

6)

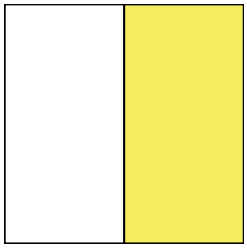

A. Three Quarters
B. One Quarter
C. One Half

7)

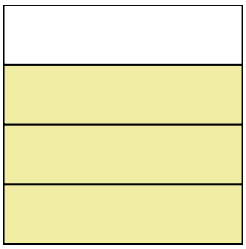

A. Two Quarters
B. One Quarter
C. Three Quarters

8)

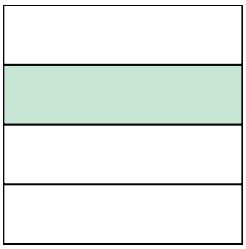

A. Two Quarters
B. One Quarter
C. Three Quarters

9)

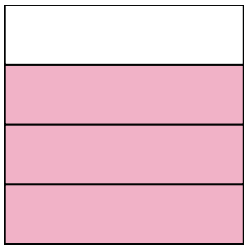

A. Two Quarters
B. Three-Fourths
C. One Quarter

10)

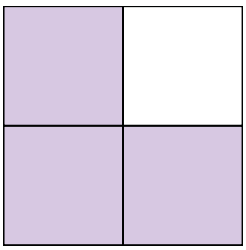

A. One Quarter
B. Three Quarters
C. Two Quarters

11)

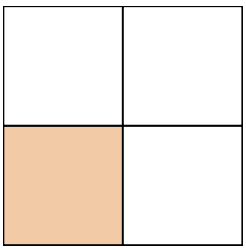

A. One Quarter
B. Two Quarters
C. Three Quarters

12)

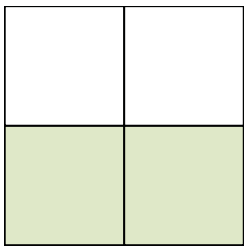

A. Three Quarters
B. Two-Fourths
C. One Quarter

Answers

1. **B**
2. **C**
3. **B**
4. **C**
5. **A**
6. **C**
7. **C**
8. **B**
9. **B**
10. **B**
11. **A**
12. **B**

1-10	92	83	75	67	58	50	42	33	25	17
11-12	8	0								