Naming Fractions

Name:

Determine which letter best describes the shaded portion.

1)

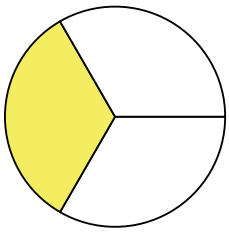

A. One Quarter
B. Three Quarters
C. One-Third

2)

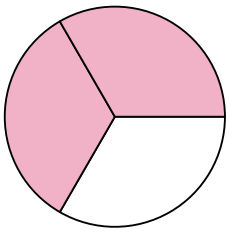

A. One Quarter
B. Two Quarters
C. Two-Thirds

3)

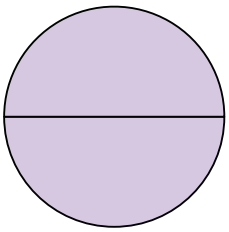

A. Two Quarters
B. One Quarter
C. Two Halves

4)

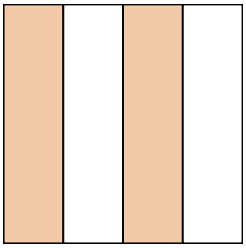

A. Three Quarters
B. One Quarter
C. Two-Fourths

5)

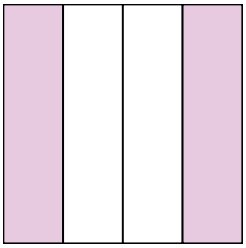

A. Three Quarters
B. One Quarter
C. Two Quarters

6)

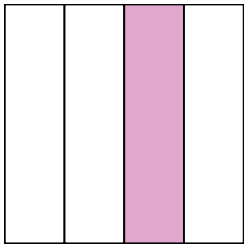

A. Two Quarters
B. One Quarter
C. Three Quarters

7)

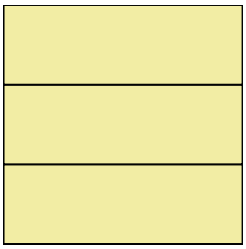

A. One Quarter
B. Two Quarters
C. Three-Thirds

8)

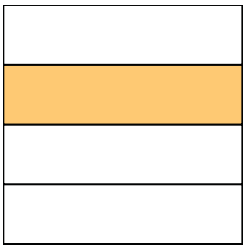

A. Three Quarters
B. One-Fourth
C. Two Quarters

9)

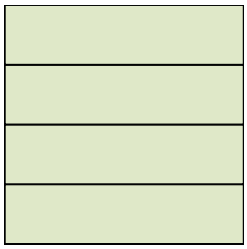

A. One Quarter
B. Two Quarters
C. Four-Fourths

10)

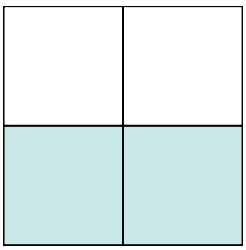

A. Three Quarters
B. Two Quarters
C. One Quarter

11)

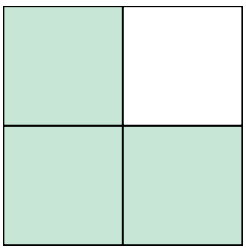

A. Two Quarters
B. One Quarter
C. Three-Fourths

12)

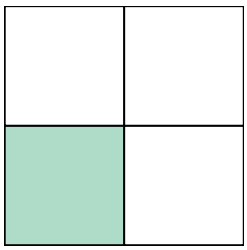

A. Two Quarters
B. Three Quarters
C. One Quarter

Answers

1. _____
2. _____
3. _____
4. _____
5. _____
6. _____
7. _____
8. _____
9. _____
10. _____
11. _____
12. _____

1-10	92	83	75	67	58	50	42	33	25	17
11-12	8	0								

Naming Fractions

Name: **Answer Key**

Determine which letter best describes the shaded portion.

1)

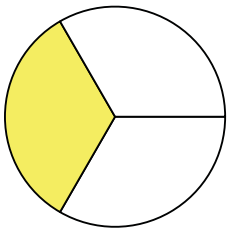

A. One Quarter
B. Three Quarters
C. One-Third

2)

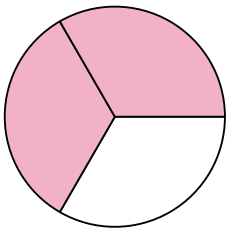

A. One Quarter
B. Two Quarters
C. Two-Thirds

3)

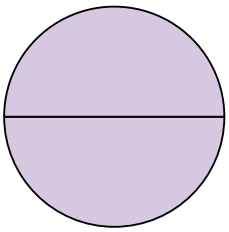

A. Two Quarters
B. One Quarter
C. Two Halves

4)

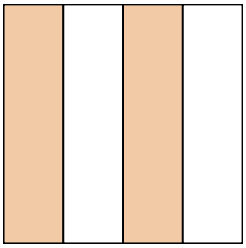

A. Three Quarters
B. One Quarter
C. Two-Fourths

5)

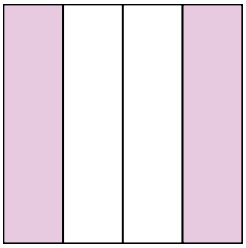

A. Three Quarters
B. One Quarter
C. Two Quarters

6)

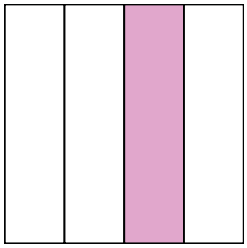

A. Two Quarters
B. One Quarter
C. Three Quarters

7)

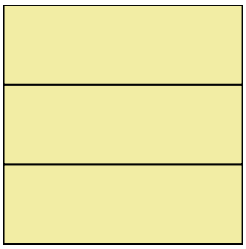

A. One Quarter
B. Two Quarters
C. Three-Thirds

8)

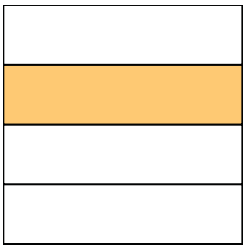

A. Three Quarters
B. One-Fourth
C. Two Quarters

9)

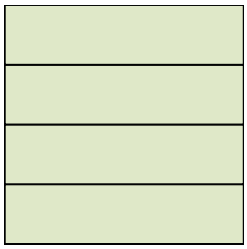

A. One Quarter
B. Two Quarters
C. Four-Fourths

10)

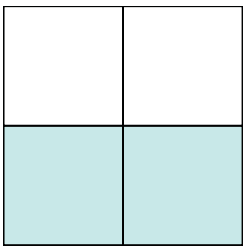

A. Three Quarters
B. Two Quarters
C. One Quarter

11)

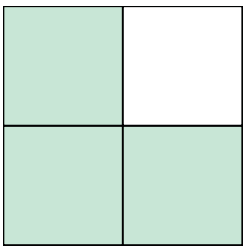

A. Two Quarters
B. One Quarter
C. Three-Fourths

12)

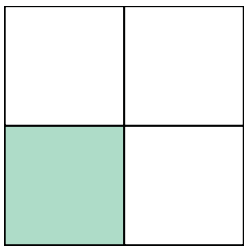

A. Two Quarters
B. Three Quarters
C. One Quarter

Answers

1. C
2. C
3. C
4. C
5. C
6. B
7. C
8. B
9. C
10. B
11. C
12. C

1-10	92	83	75	67	58	50	42	33	25	17
11-12	8	0								