Name Date

SHADE THE SQUARES SHEET 2

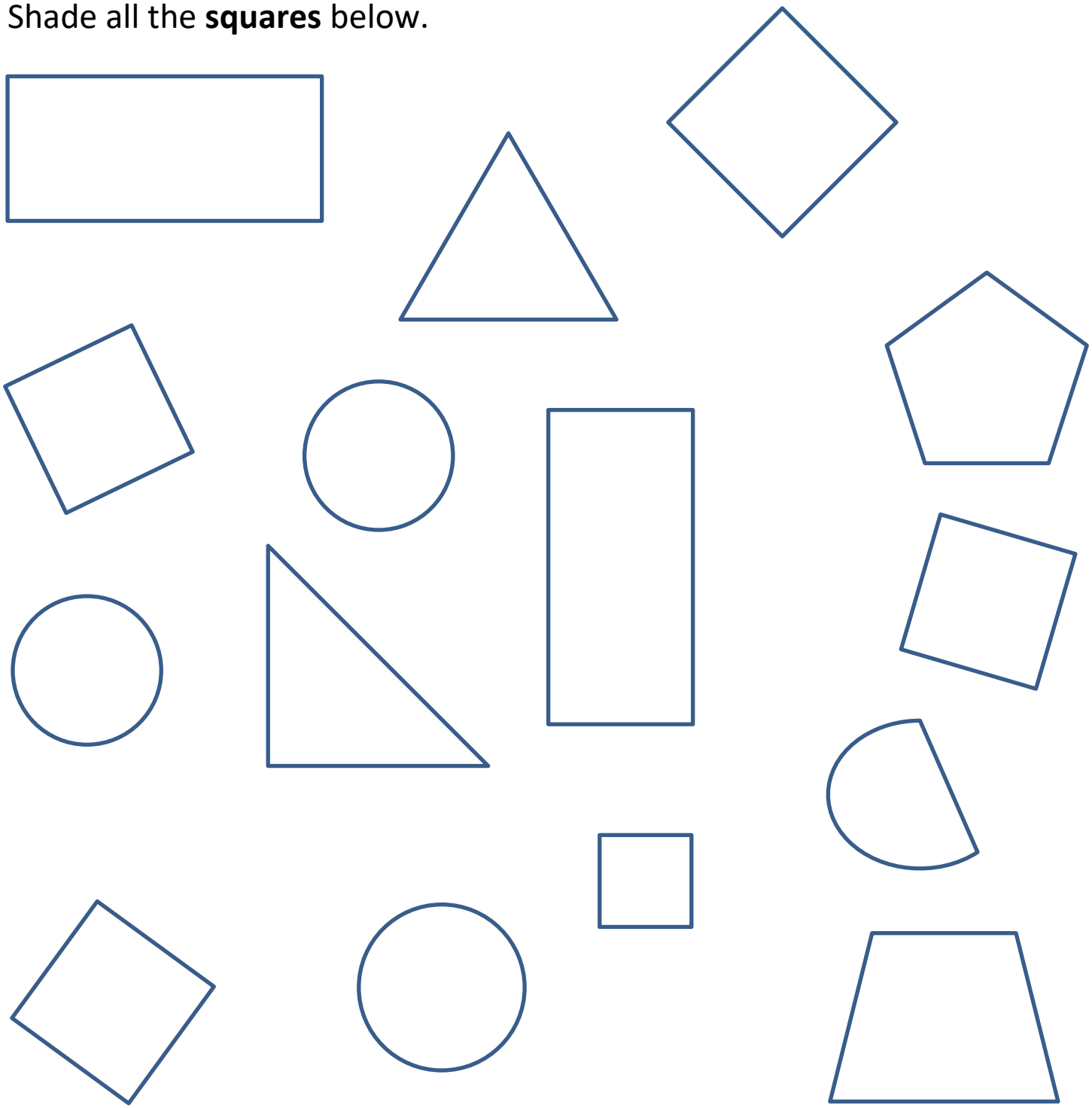

Shade all the **squares** below.

How many squares can you count? ____

Free Math Sheets, Math Games and Math Help
MATH-SALAMANDERS.COM

Name Date

SHADE THE SQUARES SHEET 2 ANSWERS

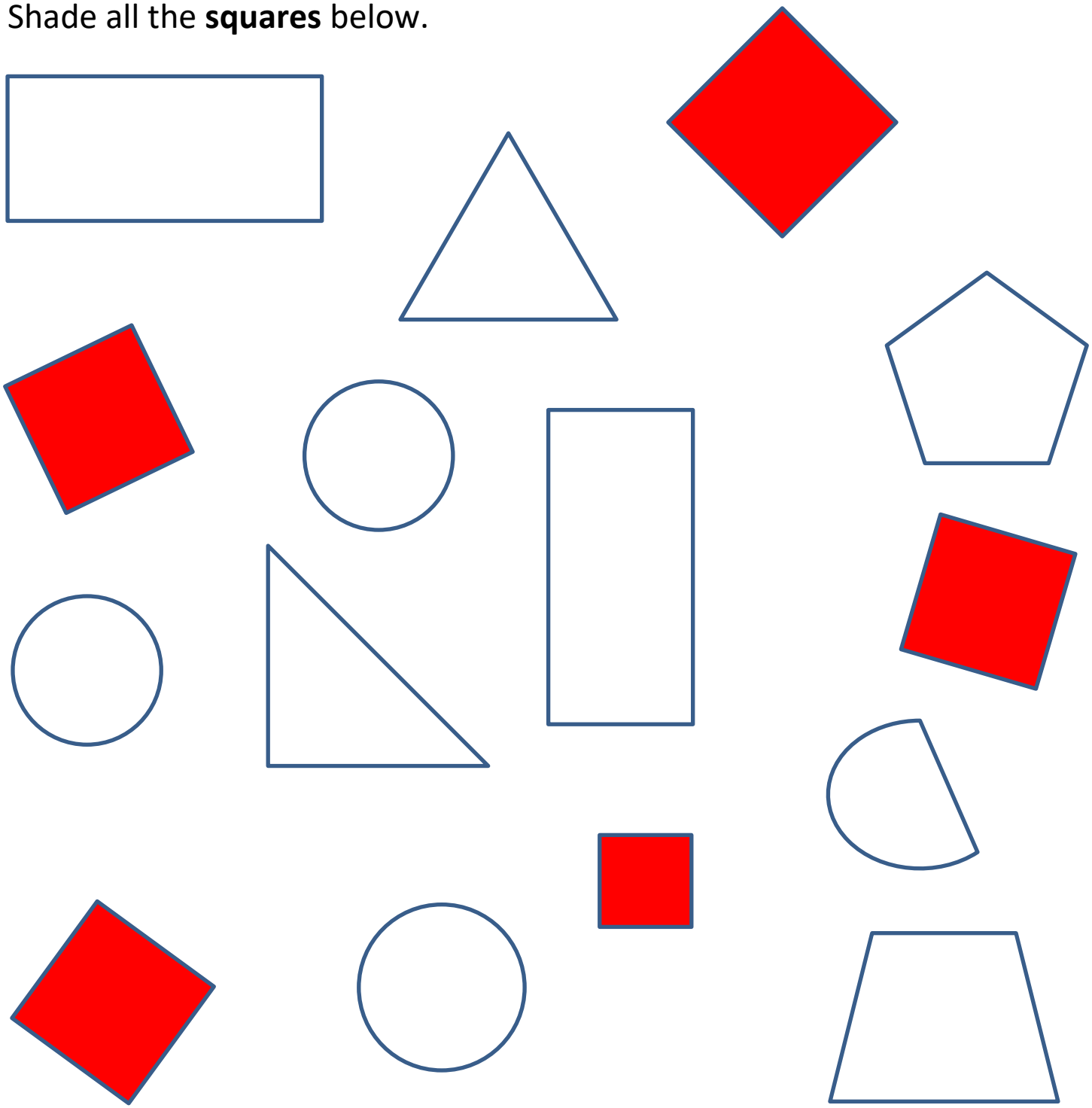

Shade all the **squares** below.

How many squares can you count? 5

Free Math Sheets, Math Games and Math Help
MATH-SALAMANDERS.COM